Name:_____

Number the steps in an apple's lifecycle

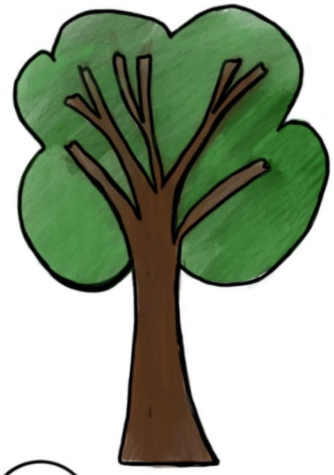

Tree

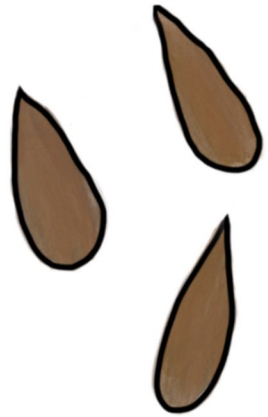

Seeds

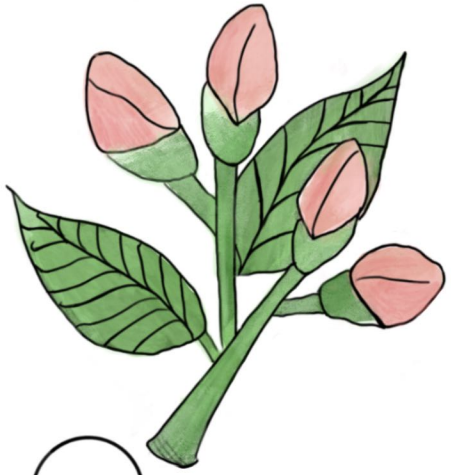

Bloom

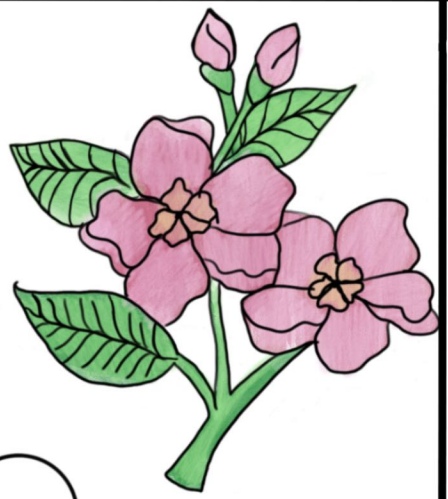

Flower

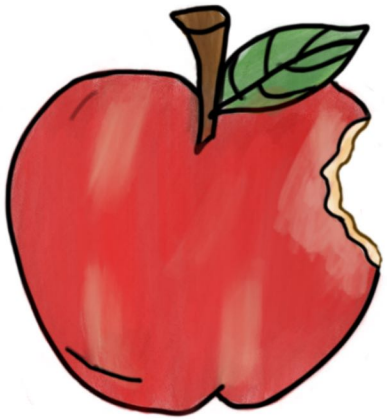

Eaten fruit

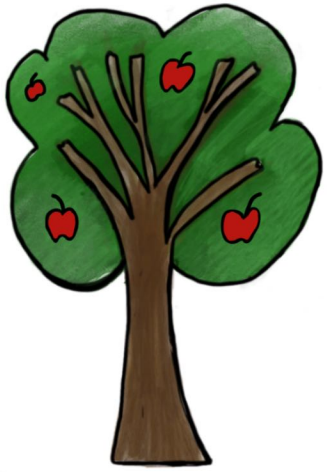

Apple tree

MASSACHUSETTS FARM TO SCHOOL